NAME | **DATE**

Fraction Identification Version A

1

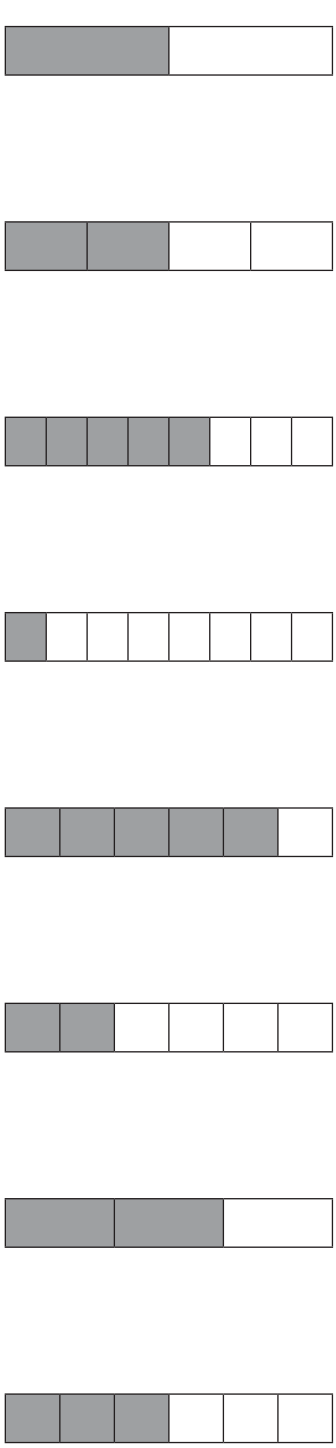

Write a number beside each fraction. Then draw a line from the picture to the fraction name in words. The first one is done for you.

$\frac{1}{2}$

two-sixths

five-eighths

two-fourths

three-sixths

five-sixths

one-half

two-thirds

one-eighth

 © The Math Learning Center | mathlearningcenter.org