NAME | **DATE**

Ten & More Record Sheet Version A

Write a "ten and more" equation for each pair of ten-frames.

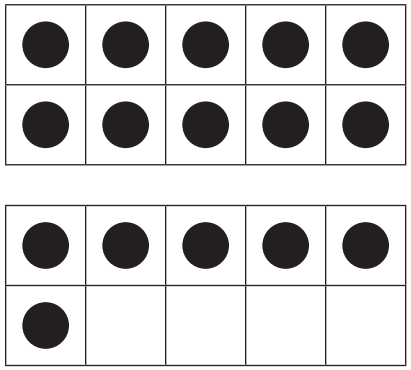

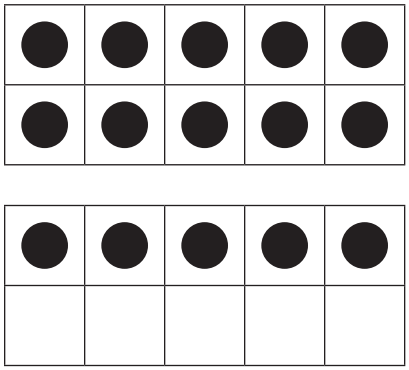

1	2

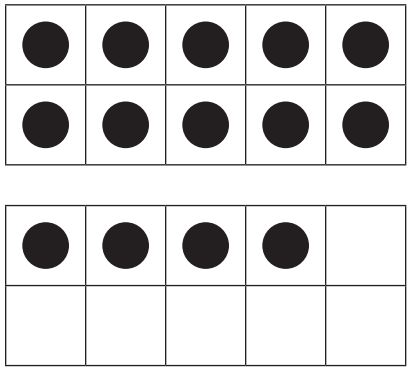

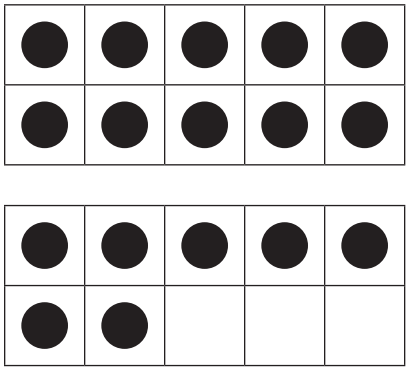

3	4

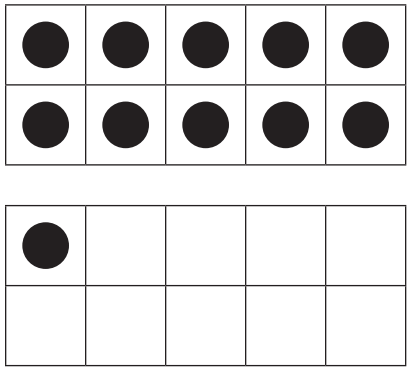

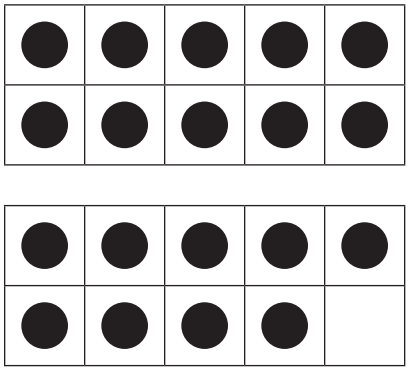

5	6

 © The Math Learning Center | mathlearningcenter.org